Annie counts how many muffins she has.

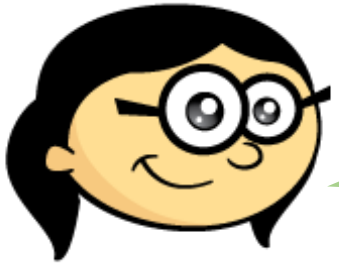

I have 35 muffins.

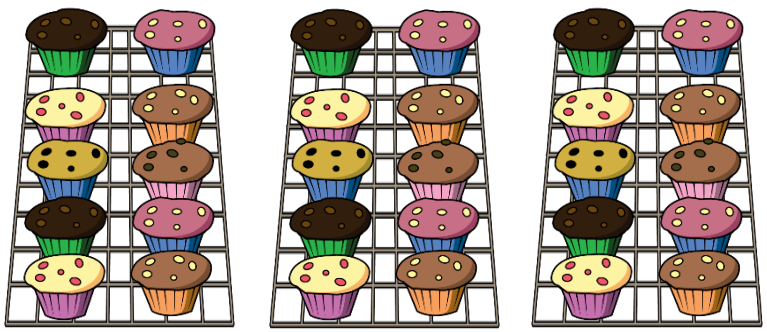

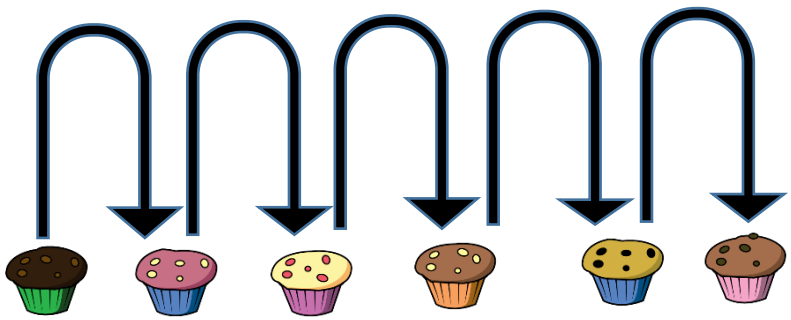

30	31	32	33	34	35	36	37	38	39	40

Do you agree with Annie?
Explain your answer.

© White Rose Maths 2019

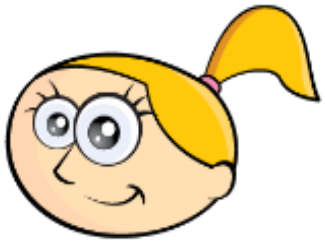

Eva is counting from 38 to 24

Will she say the number 39?
Will she say the number 29?
Will she say the number 19?

Explain how you know.

© White Rose Maths 2019

Ron and Whitney are counting.

Ron says:

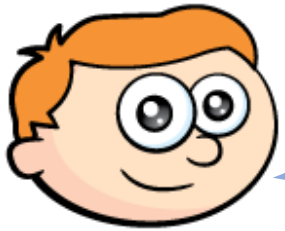

43, 42, 41, 40, 41, 42

Whitney writes:

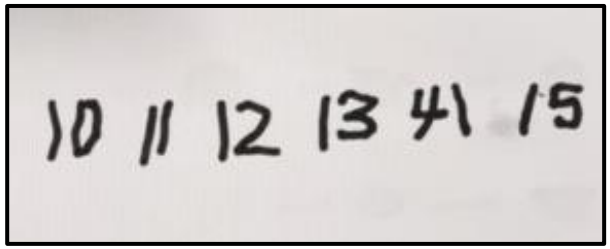

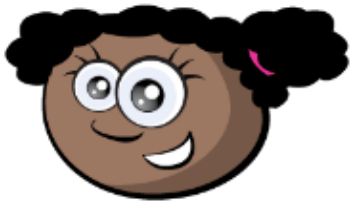

Can you spot their mistakes?

© White Rose Maths 2019

The children are completing the part whole models.

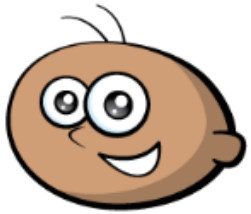

Tommy

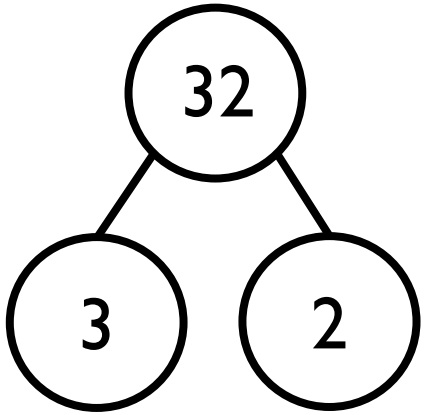

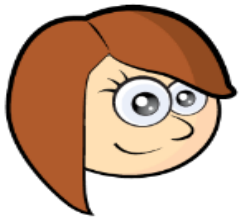

Rosie

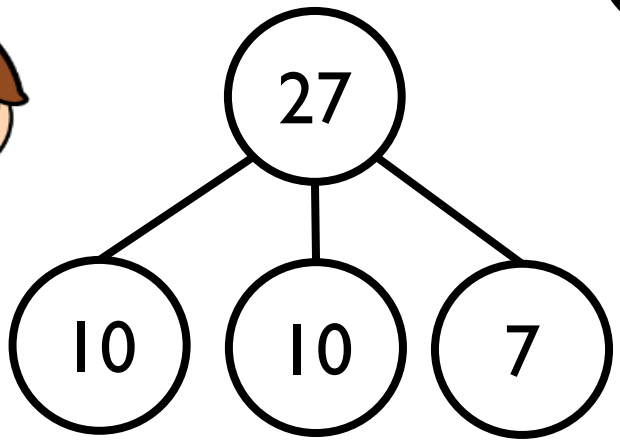

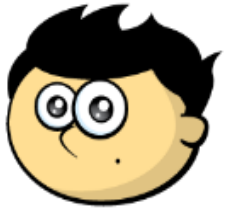

Jack

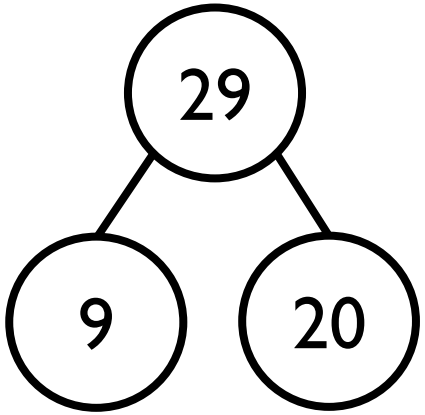

Are they correct?
Explain why.

© White Rose Maths 2019

Dora and Amir both try to build the same number.

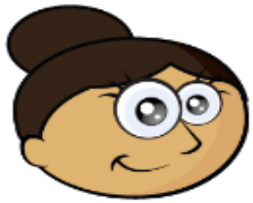

Dora

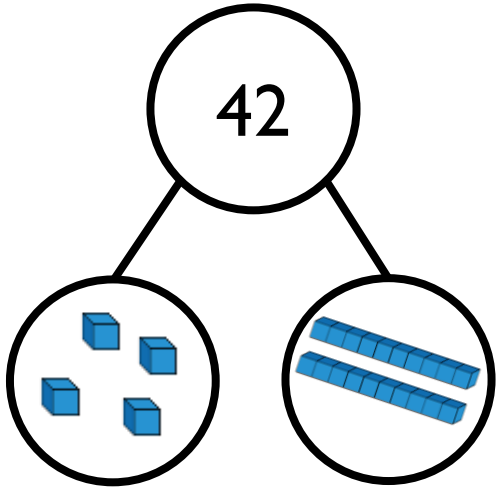

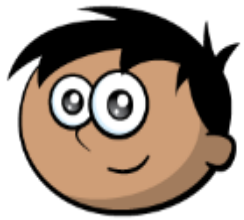

Amir

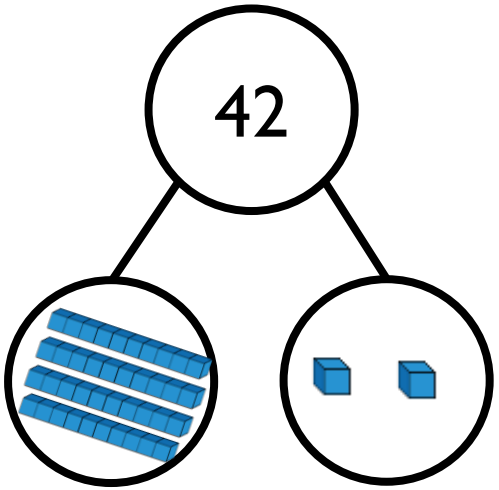

Who is correct?

Can you explain the mistake that has been made?

© White Rose Maths 2019

Sort the representations in to two groups.

23

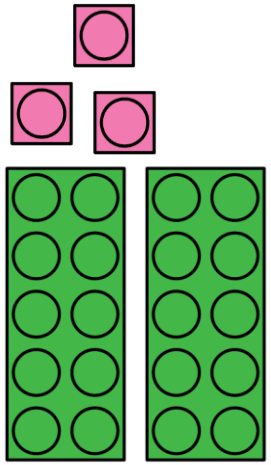

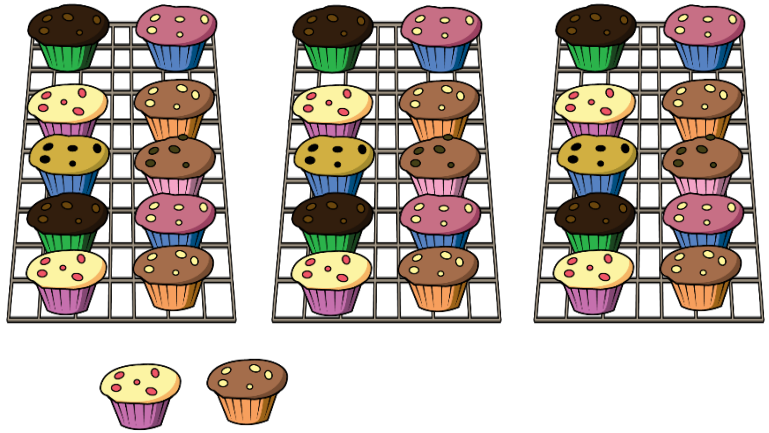

Three tens and 2 ones

Twenty and three

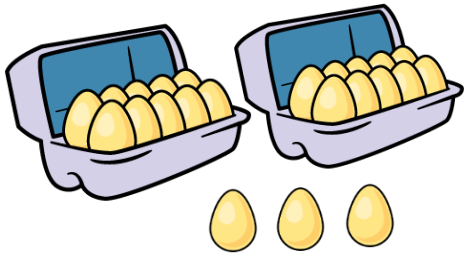

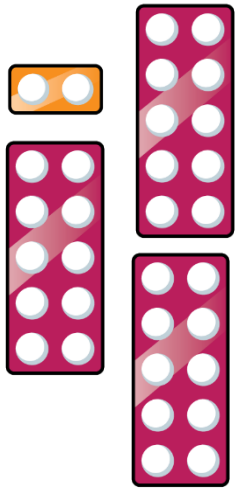

Explain how you have sorted them.
Can you add your own representations?

© White Rose Maths 2019

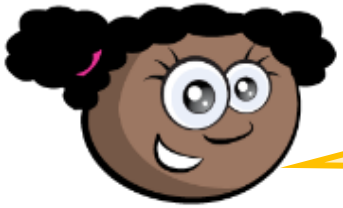

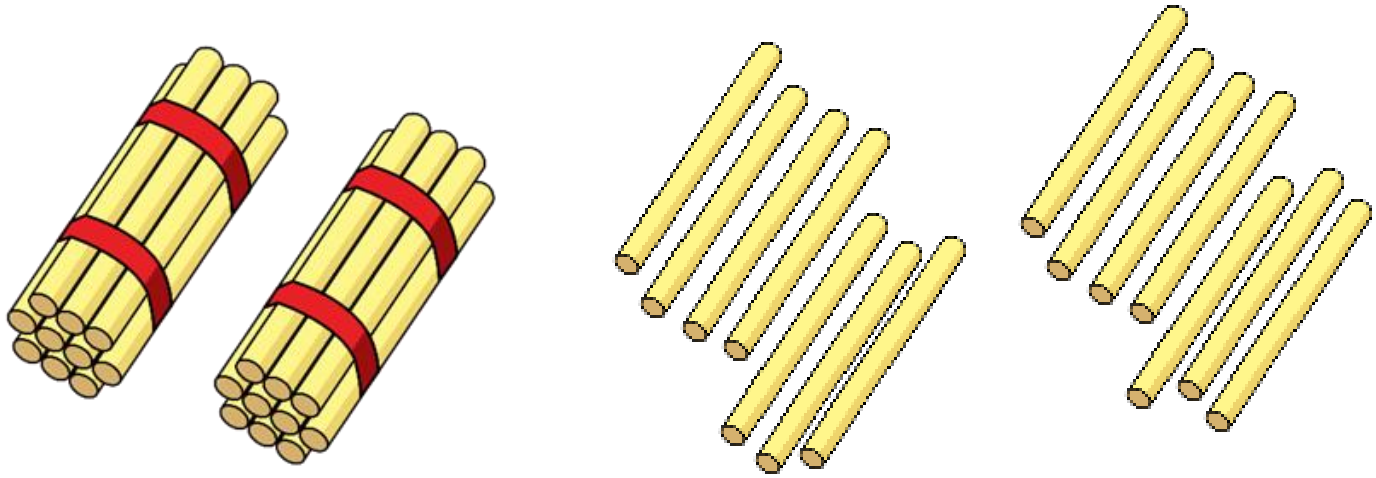

Whitney says,

I have 2 tens and 14 ones.

How many straws does Whitney have?

© White Rose Maths 2019