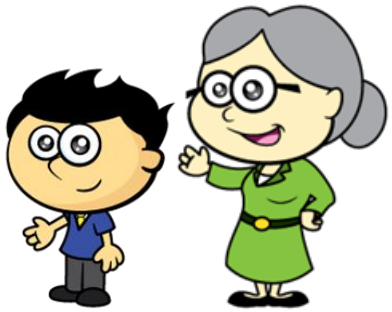

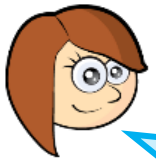

Rosie, Alex and Mo are comparing the height of Mrs Rose and Jack.

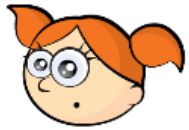

Rosie

Mrs Rose is tall than Jack.

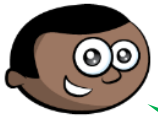

Alex

Jack is short than Mrs Rose.

Mo

Mrs Rose is longer than Jack.

Can you improve their sentences to make them more accurate?

© White Rose Maths 2019

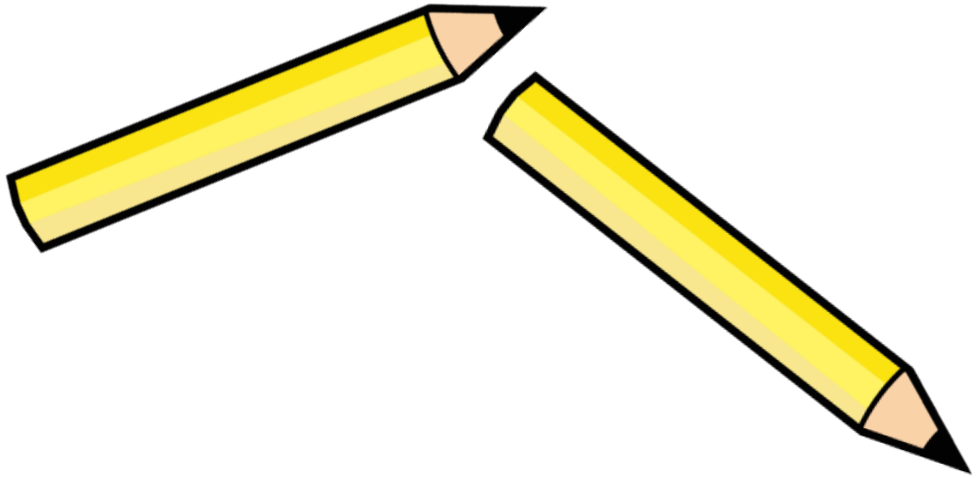

Eva thinks the pencils are the same length.

How can Eva check if she is correct?

© White Rose Maths 2019

Using different equipment, can you find an object which is longer than your rubber but shorter than your pencil?

© White Rose Maths 2019

True or false?

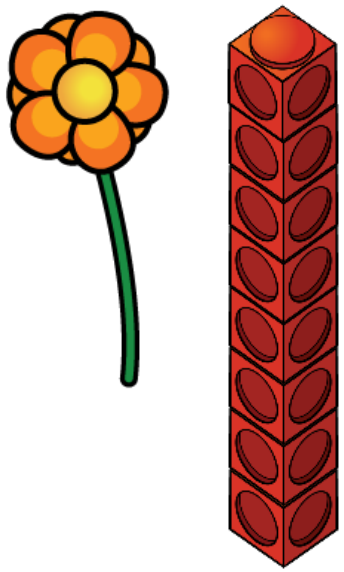

The flower is 8 cubes tall.
Explain your answer.

© White Rose Maths 2019

Whitney measures the length of two toys.

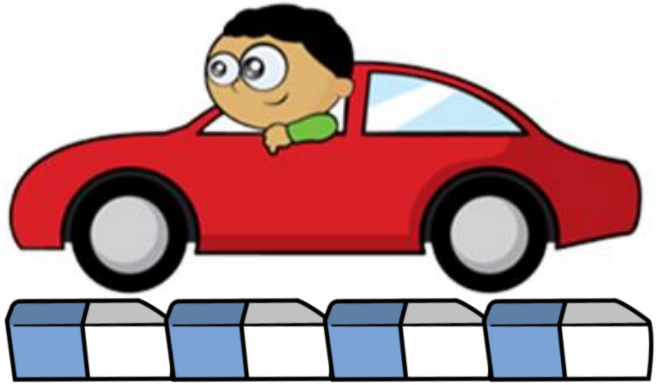

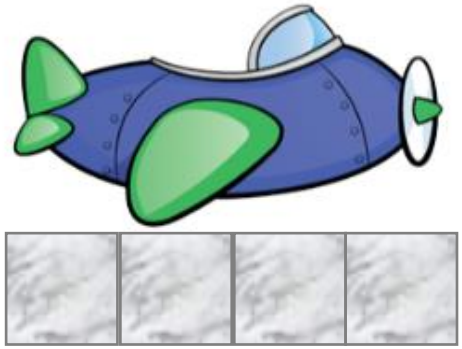

She says,

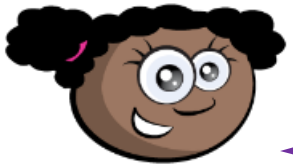

The toys are the same length.

Do you agree with Whitney?
Explain your answer.

© White Rose Maths 2019